Math 1015: Homework #10

In all questions, please make your answers legible. Draw your pictures big enough so I can tell what you're doing.

Question 1. For each of these graphs, draw an Euler circuit or Euler path, or say why none exists.

a)

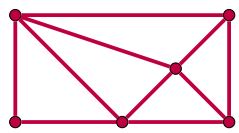

b)

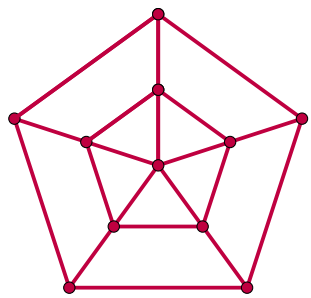

c)

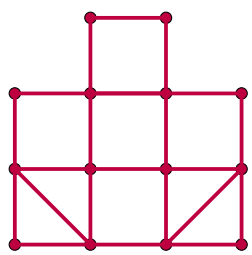

d)

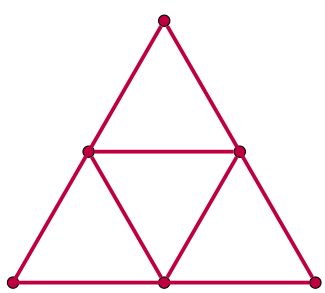

Question 2. For each part, please find a minimum duplication circuit, and a minimum duplication path:

a)

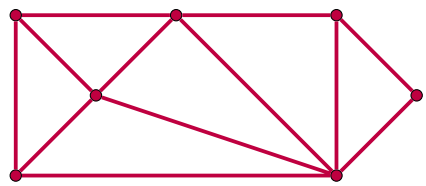

b)

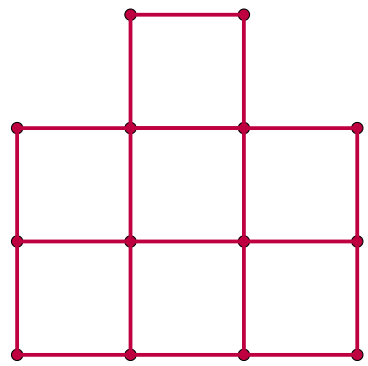

Question 3.

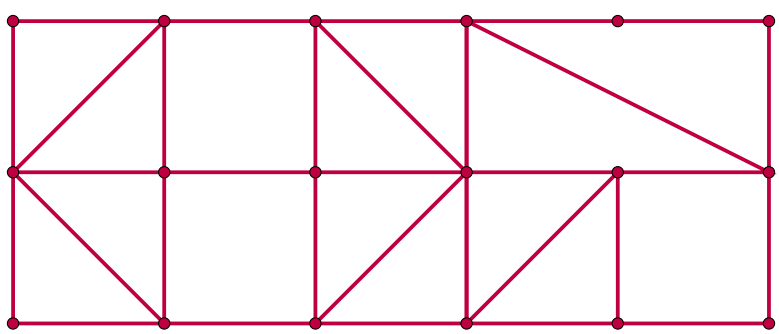

Both parts are about this graph:

a) Please find an Euler path.

b) Please find a minimum duplication circuit.

c) Please explain why it's not very interesting to find a minimum duplication path, given what you've already done.